Lab 1: Introduction to DC Circuits and Laboratory Equipment

P116A, Fall 2019

1 Pre-lab Calculations

For each of the calculations below, first calculate a general formula, then evaluate your formula for the specific component values listed in this lab description. Specify the direction (e.g. up or down in the diagram) of currents.

1) For Fig. 1, calculate the voltage at point V_{out} in (a) and the current through resistors R_1 and R_2 in (b).

2) Calculate the voltage at points P_1, P_2, and P_3 and the current through resistors R_1, R_2 and R_3 for the circuit in Fig. 2

3) Calculate the Thévenin equivalents for both circuits in Fig. 3

2 Introduction

In this lab, you will become familiar with some essential electronics lab equipment: voltage supplies, bread boards, digital multimeter (DMM), and function generator. You will experimentally verify the DC circuit analysis techniques which we have developed in class.

3 Resistors in Series and Parallel

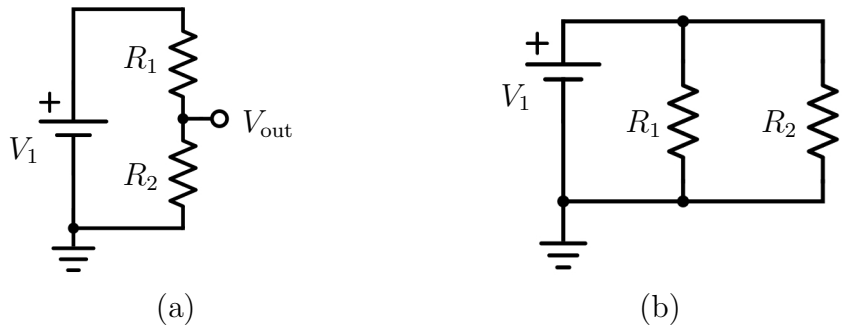

Figure 1: Circuit diagrams for (a) a voltage divider circuit and (b) a current divider circuit.

The one circuit you will most frequently encounter in life is the humble voltage divider, shown in Fig. 1a. Build a divider with $V_1 = 10\ V$, $R_1 = 8.2\ \text{k}\Omega$. Measure V_{out} for values $R_2 = 3.9$, 8.2 and 15 kΩ.

Using the same components, build the current divider shown in Fig. 1b with $V_1 = 10\ V$, $R_1 = 8.2\ \text{k}\Omega$. Using your DMM as an ammeter (current measurement device) measure the current through R_1 and R_2 for with $R_2 = 3.9$, 8.2 and 15 kΩ. Make sure to measure the magnitude and direction of the current (up or down in the diagram) and remember that to use your DMM as an ammeter, you must pass the current through the meter.

As we will learn, one sign of a poorly design circuit is a strict requirement on the value of a particular component, such as a resistor. But what do you do when you don't have the exact value of a resistor that you need? An old timer's trick (of somewhat dubious utility considering that 0.1% tolerance resistors cost about six cents) is to trim down a standard E12 resistor by adding a larger resistor in parallel. Trim your 8.2 kΩ resistor to achieve a resistance of $5.0 \pm 0.1\ \text{k}\Omega$.

4 DC Circuit Analysis

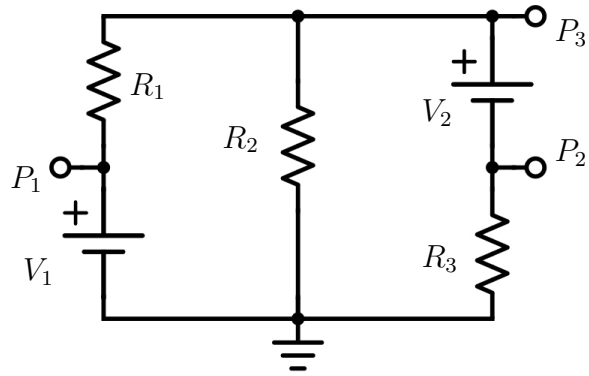

Figure 2: Circuit diagram with resistors in series and parallel.

Build the circuit shown in Fig. 2 with components $V_1 = 10$ V, $V_2 = 5$ V, $R_1 = 3.3$ kΩ, $R_2 = 3.9$ kΩ, and $R_3 = 8.2$ kΩ. Measure the voltages at points P_1,P_2 and P_3 and the currents (magnitude and direction) through each resistor. Show that these match the results from circuit analysis, and explicitly verify Kirchhoff's voltage law through three loops and Kirchhoff's current law at two three-way junctions.

5 Thévenin Equivalent Circuits

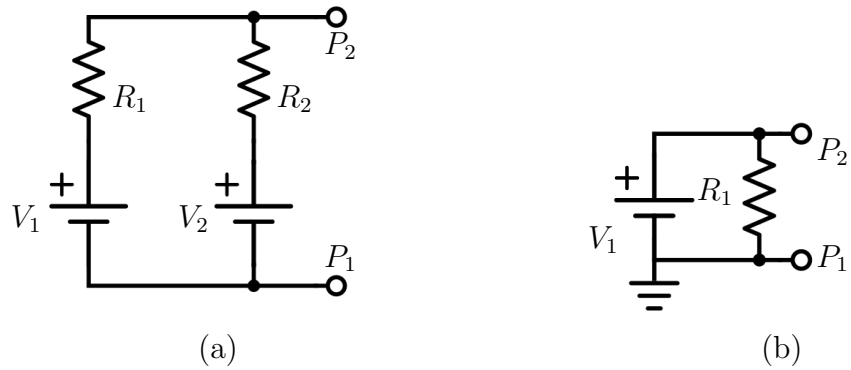

Build the circuit shown in Fig. 3a with $V_1 = 5$ V, $V_2 = 15$ V, $R_1 = 12$ kΩ and $R_2 = 27$ kΩ.

Measure the short-circuit current and the open circuit voltage between P_1 and P_2, and confirm that this matches your calculation for the Thévenin Equivalent circuit. Choose three appropriate resistance values (a sketch of the IV curve for the Thévenin circuit will help) to confirm the linear response of the circuit.

Sometimes the short-circuit current is purely theoretical. If you attempt to short circuit points P_1 and P_2 for the circuit in Fig. 3b you will *destroy your ammeter.* **So don't do that!** Build the circuit in Fig. 3b $V_1 = 5$ V and $R_1 = 3.3$ kΩ. **Then, do not measure the short-circuit current!** Instead, measure the open circuit voltage, as well as the voltage for three resistances in the range from 1 kΩ to 10 MΩ.

Figure 3: Diagrams for determining Thévenin equivalent circuits. Be careful with circuit (b): if you short circuit the points P_1 and P_2 you will *destroy your ammeter*. **So don't do that!**

6 Limitations of Test Equipment

Ideally, your DMM would not effect the circuit you are measuring at all, but this is not the case. An ideal ammeter has zero resistance (no voltage change as the current passes through unaffected) and an ideal voltmeter has infinite resistance (no effect from parallel resistance when measuring across two points). In reality, your DMM has a small non-zero resistance when used as an ammeter, and a large (but non-infinite) resistance when used as a voltmeter.

Build the voltage divider of Fig. 1a but with $V_1 = 10$ V and $R_1 = R_2 = 10$ MΩ. Compare the value your measure with what you predict. Calculate the resistance of your voltmeter.

7 Lab Report

You should include all measurements made in this lab and compare them to your calculated values. For the Thévenin equivalent circuits, also provide IV curves showing your measured values as points. Answer the questions posed in the text.